Counting 10–20

Directions: Count how many objects are in each set. Write the number in the box.

1.

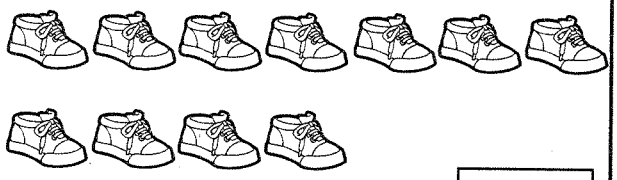

2.

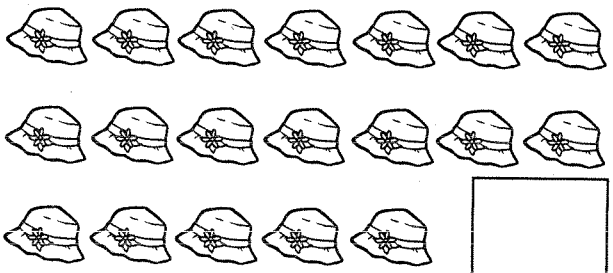

3.

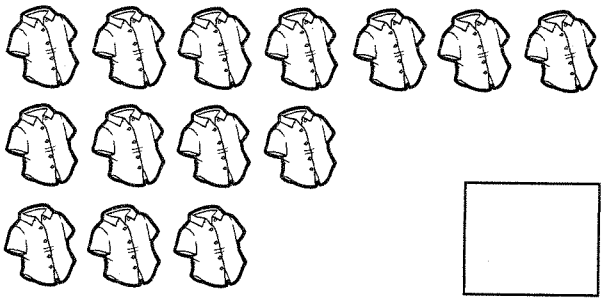

4.

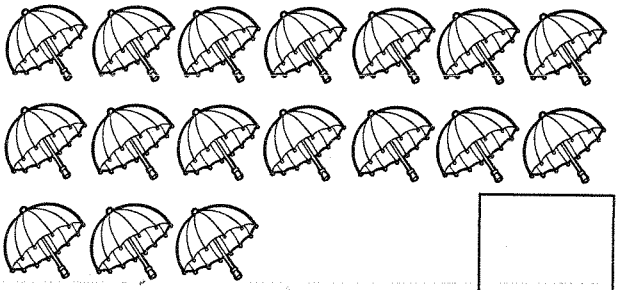

5.

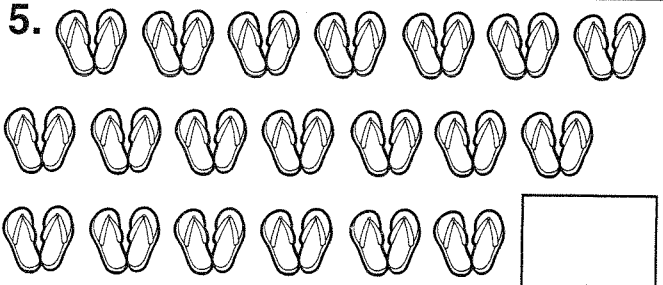

6.

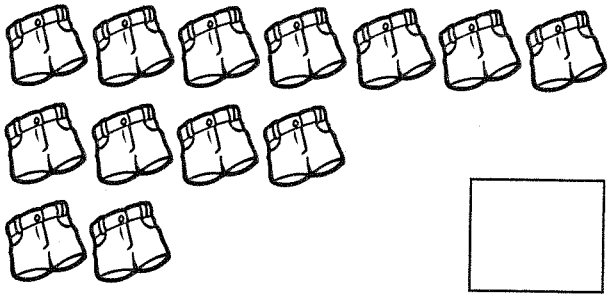

7.

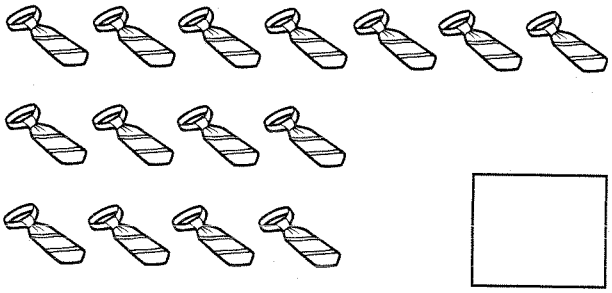

8.

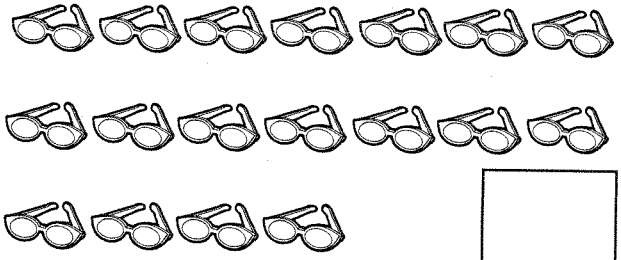

9.

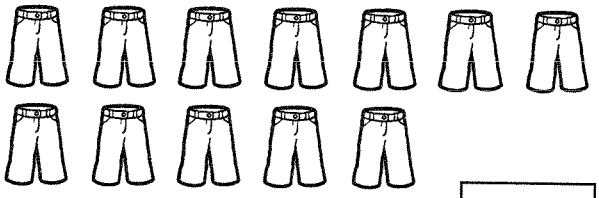

10.

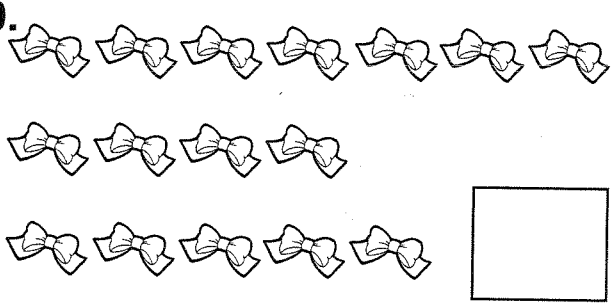

Before and After

Directions: Read the number in the box. Write the number that comes before and after that number.

1.

_____ 4 _____

2.

_____ 13 _____

3.

_____ 21 _____

4.

_____ 9 _____

5.

_____ 17 _____

6.

_____ 28 _____

7.

_____ 5 _____

8.

_____ 19 _____

9.

_____ 25 _____

10.

_____ 1 _____

Number Lines

Directions: Fill in the missing numbers on the number lines.

1.

0 1 ___ 3 4 ___ 6 7 ___ 9

2.

10 11 12 ___ 14 ___ ___ 17 18

3.

14 15 ___ 17 18 19 ___ 21 22 ___

4.

9 ___ 11 12 13 ___ 15 ___ 17 18

5.

20 ___ ___ 23 24 25 ___ ___ 28 ___

 ©Teacher Created Resources, Inc.

Larger Numbers

Directions: Compare the two numbers in each box. Circle the larger number. Put an **X** on the smaller number.

1. 7 10	**2.** 2 4	**3.** 8 3
4. 12 9	**5.** 18 20	**6.** 14 17
7. 6 13	**8.** 5 1	**9.** 11 4
10. 16 15	**11.** 13 19	**12.** 10 20